Hall 2024-10-29 Net Force Worksheet

Question #1

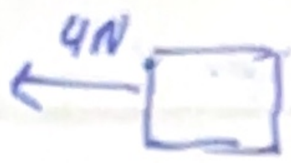


Net force: 4N

Question #2

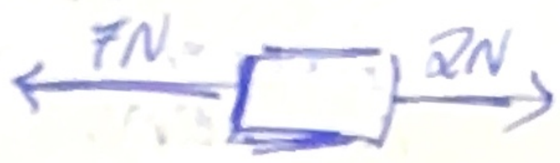


Question #3

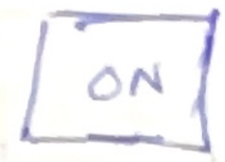


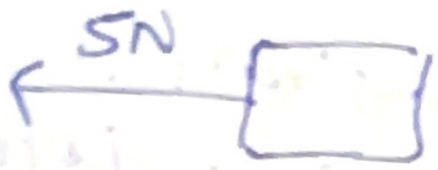


Question #4

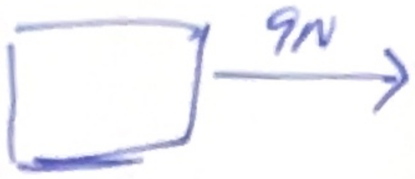


Question #5

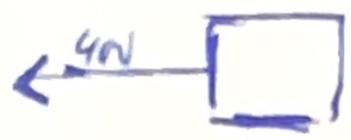


Question #6

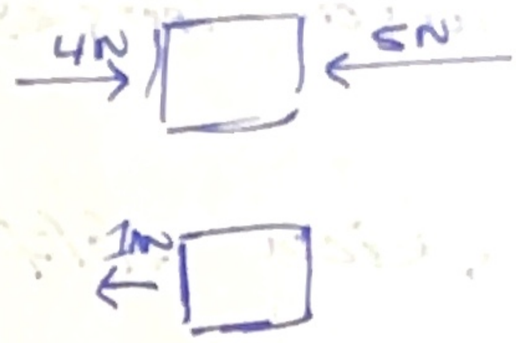


Question #7

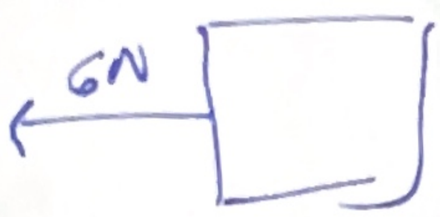


Question #8

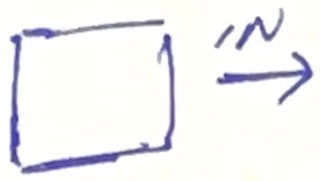


Question #9

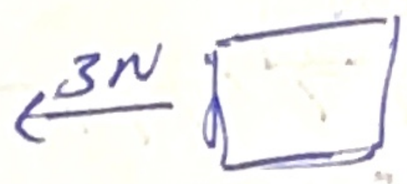


Question #10

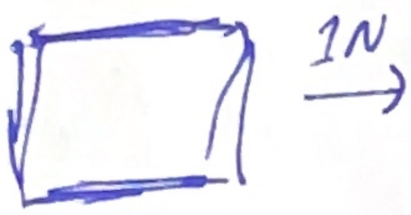


Question #11

Net force is the sum or total of all forces taking direction into account.

Question #12

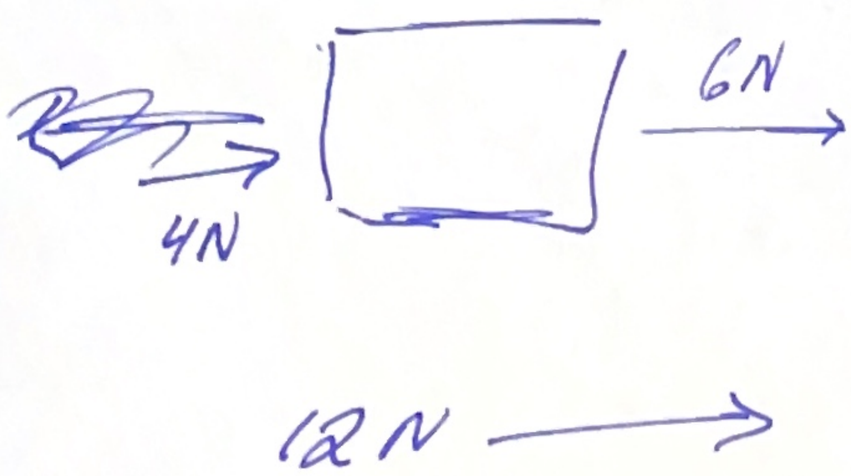


Question #13

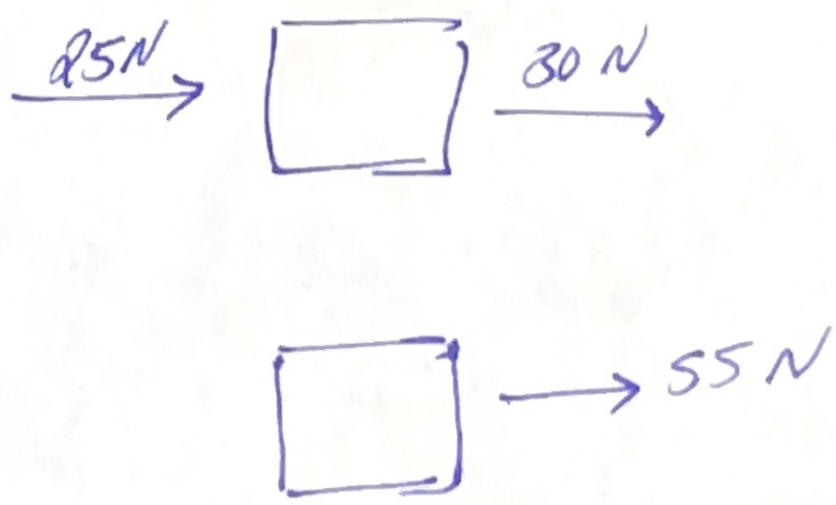

Question #14

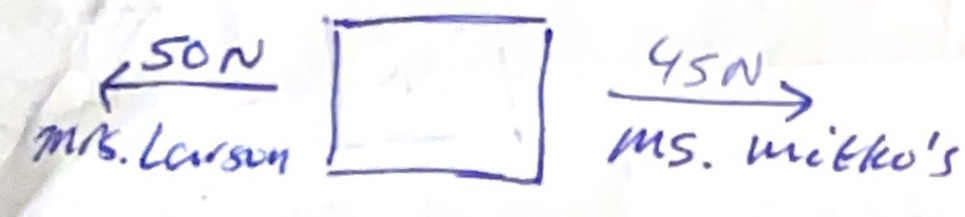


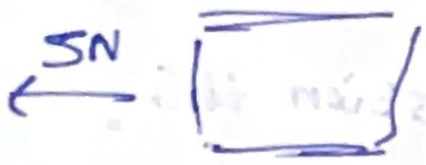


Mrs. Larson looses.

Question #15
are where the forces are equal to 0N.

Question #16
One where the netforce is not 0.

Question #17

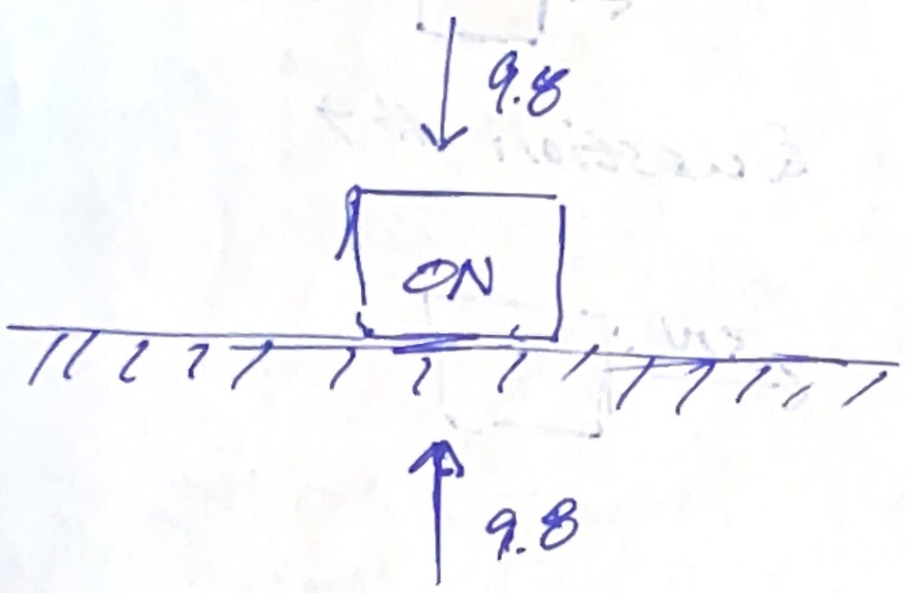